Total No. of Questions—**8**] [Total No. of Printed Pages—**6**

Seat No.	

[5057]-2069

S.E. (Information Technology) (First Semester)

EXAMINATION, 2016

DISCRETE STRUCTURES

(2015 PATTERN)

Time : Two Hours **Maximum Marks : 50**

***N.B.* :—** (*i*) Answer Q. No. **1** *or* Q. No. **2**, Q. No. **3** *or* Q. No. **4**, Q. No. **5** *or* Q. No. **6**, Q. No. **7** *or* Q. No. **8**.

(*ii*) Neat diagrams must be drawn wherever necessary.

(*iii*) Figures to the right indicate full marks.

(*iv*) Use of calculator is allowed.

(*v*) Assume suitable data, if necessary.

1. (*a*) Prove the statement is true using mathematical induction : [6]

$n^3 + 2n$ is divisible by 3 for all $n >= 1$

(*b*) A bag contains 3 red and 5 black balls and second bag contains 6 red and 4 black balls. A ball is drawn from each bag. Find the probability that : [6]

(*i*) both are red

(*ii*) both are black

(*iii*) 1 is red and 1 is black.

P.T.O.

SPPUQuestionPapers.com

Or

2. (*a*) Among 130 students, 60 study mathematics, 51 study physics and 30 study both mathematics and physics. Out of 54 students studying chemistry, 26 study mathematics, 21 study physics and 12 study both mathematics and physics. All the students studying neither mathematics nor physics are studying biology : [6]

(*i*) Find how many are studying Biology ?

(*ii*) How many not studying chemistry are studying mathematics but not physics ?

(*iii*) How many students are studying neither mathematics nor physics nor chemistry ?

(*b*) The probability that a contractor will get a plumbing contract is 2/3 and the probability that he will not get electric contract is 5/9. If the probability of getting at least one contract is 4/5. What is the probability that he will get both the contracts ? [6]

3. (*a*) Find the transitive closure of R by Warshall's algorithm where A = {1, 2, 3, 4, 5, 6} and R = $\{(x, y) \mid |x - y| = 2\}$ and draw it digraph. [6]

SPPUQuestionPapers.com

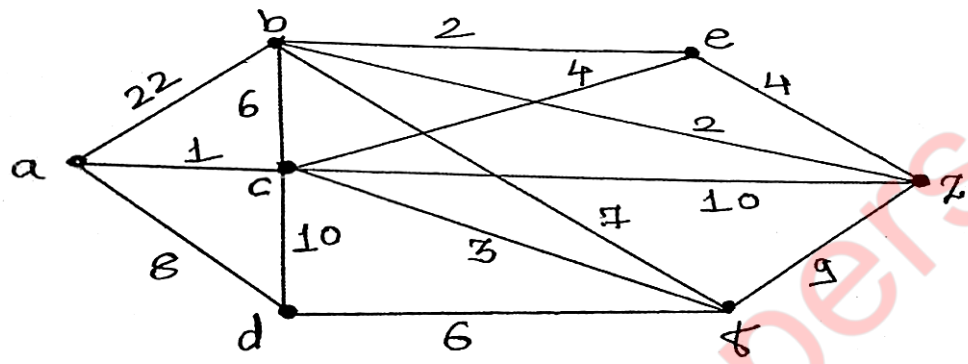

Fig. 1

Or

(*b*) Use Dijkstra's algorithm to find the shortest path from a to z : [6]

4. (*a*) What is recurrence relation ? Solve the following recurrence relation : [6]

$a_r - 4a_{r-1} + 4a_{r-2} = 0$ given that $a_0 = 1$ and $a_1 = 6$

(*b*) (*i*) What is complement of k_n and k_{mn} ? [4]

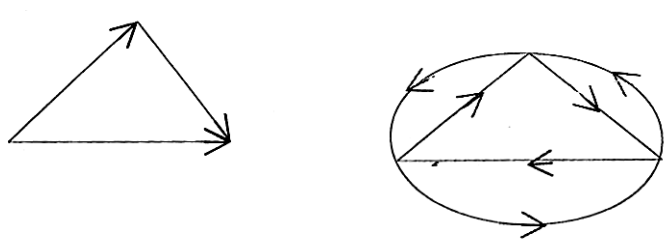

(*ii*) Is each of the following graphs strongly connected ? [2]

SPPUQuestionPapers.com

5. (*a*) A secondary storage media contains information of files with different formats. The frequency of different types of files is as follows :

Exe(20), bin(75), bat(20), jpeg(85), dat(51), doc(32), sys(26), c(19), cpp(25), bmp(30), avi(24), prj(29), lst(35), zip(37).

Using Huffman algorithm, find optimal tree and its prefix codes. [7]

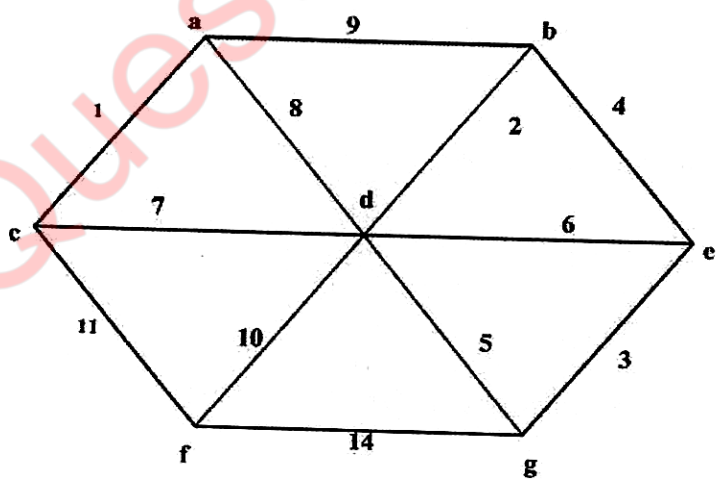

Fig. 2

(*b*) Find minimum spanning tree for the graph given below using Prim's algorithm. [6]

SPPUQuestionPapers.com

Or

6.

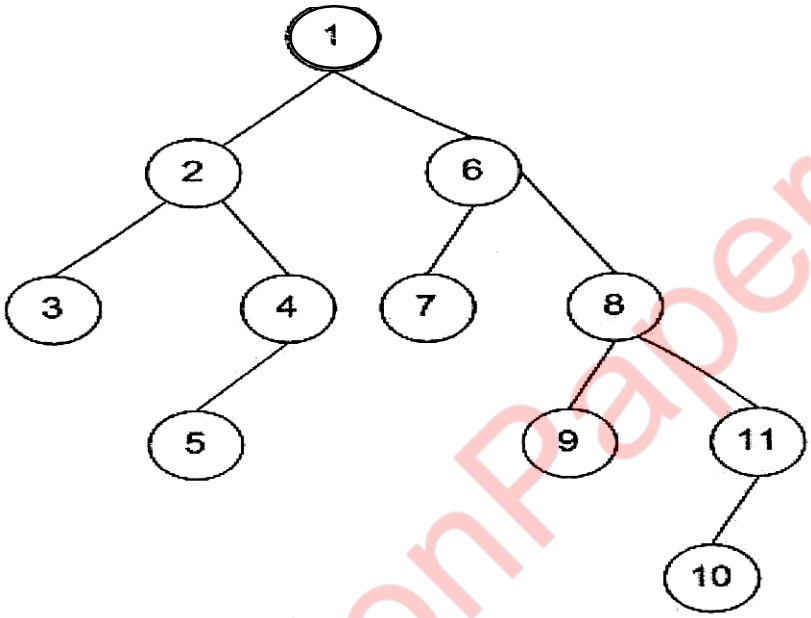

Fig. 3

(*a*) Determine the preorder, postorder and inorder traversal of the following binary tree shown in Fig. 3 : [7]

(*b*) Find minimum spanning tree for the graph given in Fig. 2 using Kruskal's algorithm. [6]

7. (*a*) What is hamming distance ? Find hamming distance between code words of : [6]

c = {(0 0 0 0), (0 1 0 1), (1 0 1 1), (0 1 1 1)}

Rewrite the message by adding even parity check bit.

(*b*) Define the following terms with suitable example : [7]

(*i*) Group

SPPUQuestionPapers.com

(*ii*) Subgroup

(*iii*) Ring

(*iv*) Monoid.

Or

8. (*a*) Let Z be the set of integers :

(*i*) Show that the operation * on Z defined by $a * b = a + b + 1$ for all $a, b \in Z$ satisfies the closure property, associative law and the commutative law.

(*ii*) Find the identity element

(*iii*) Define inverse. What is the inverse of an integer a ? [6]

(*b*) Define each of the following : [7]

(*i*) Homomorphism of group

(*ii*) Isomorphism of group

(*iii*) Semigroup

(*iv*) Abelian group

Also show that <Z6, + > is abelian group.

SPPUQuestionPapers.com